b)

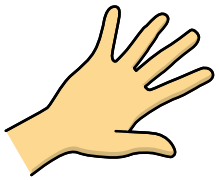

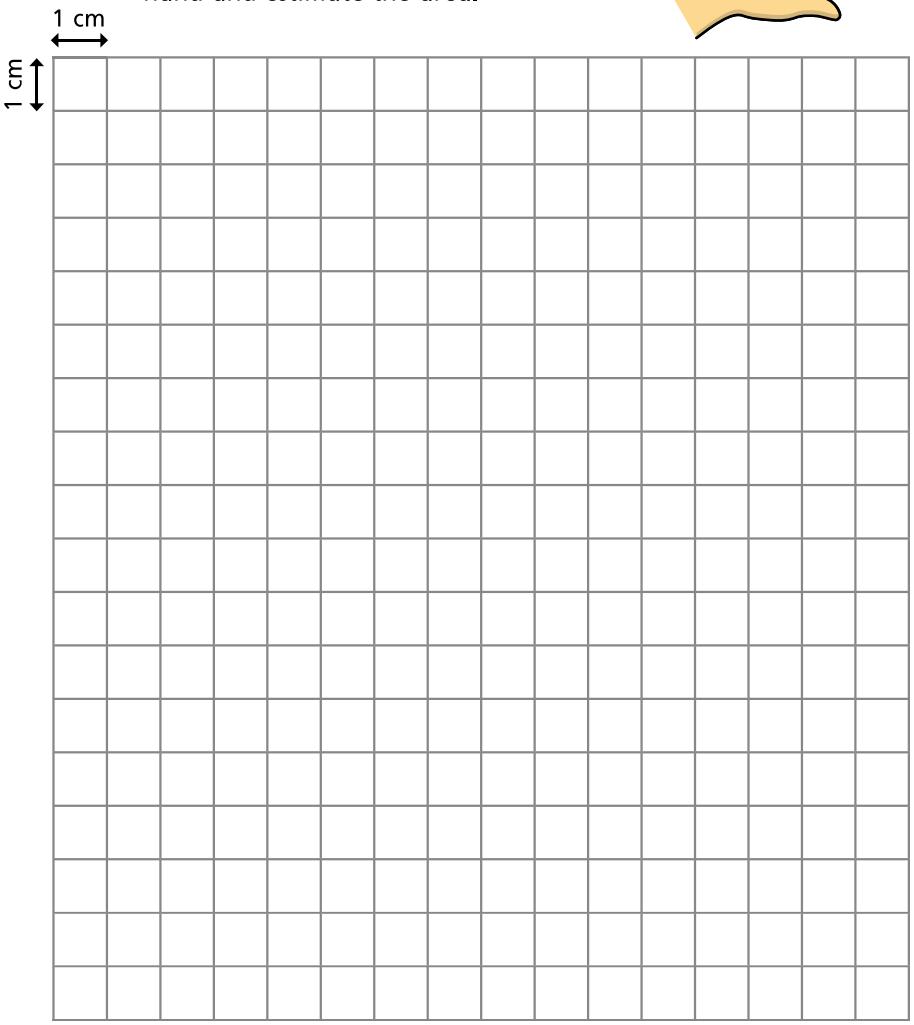

On the grid below, draw around your open hand and estimate the area.

c) Compare your estimates for a) and b). Do you notice anything?

4

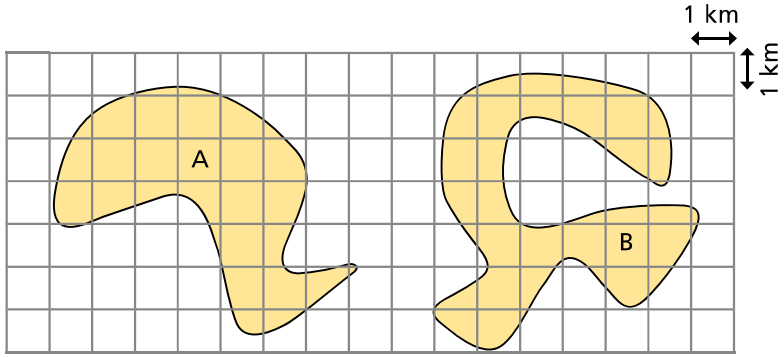

Here is the outline of two islands.

Each square represents 1 km² of land.

Which island has the greater area and how much greater is it?

5

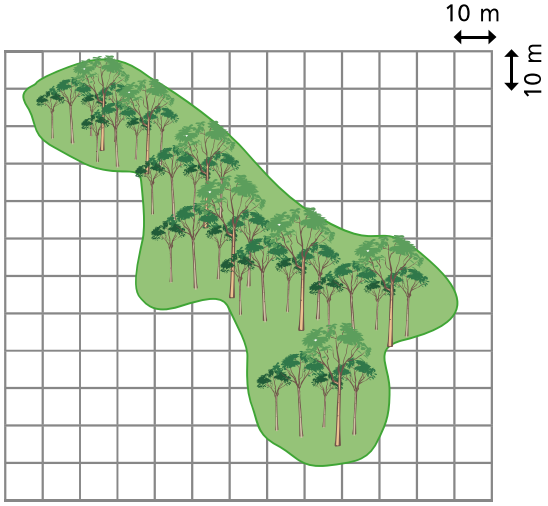

This is the outline of a large forest area.

Estimate the area of the forest.

© White Rose Maths 2019