e) 3 × 240

f) 7 × 131

5 A lorry driver travels 156 km per day.

How many kilometres will the lorry driver have travelled after 3 days?

6

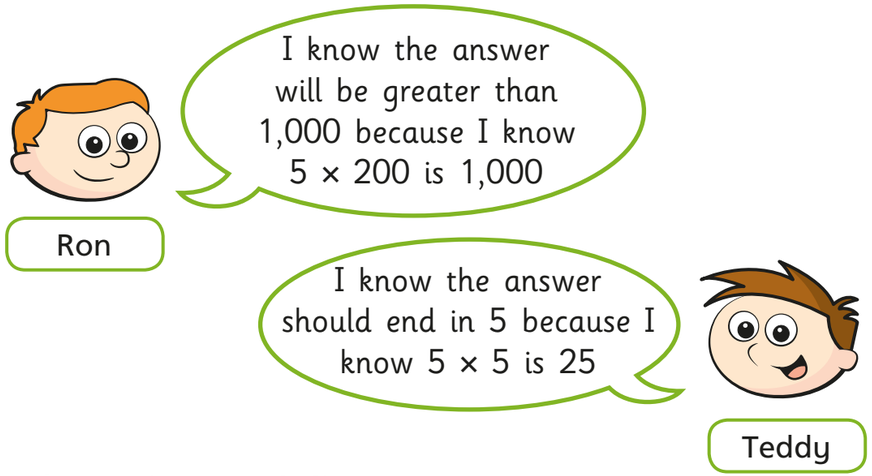

Ron and Teddy are working out 5 × 245

a) Who is correct? Circle your answer.

Ron **Teddy** **both** **neither**

b) Use a written method to work out 5 × 245

7 There are 7 year groups in a school.

There are 112 children in each year group.

How many children are there in the whole school?

8

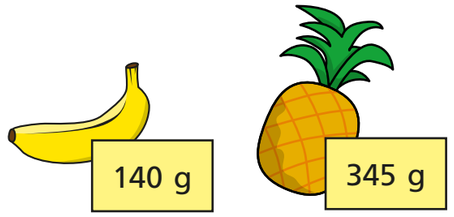

A banana weighs 140 g

A pineapple weighs 345 g

Bag **A** contains 8 bananas and bag **B** contains 3 pineapples.

Which bag weighs more and by how much?

Show your working.

Bag _____ weighs ____ g more than bag _____.

© White Rose Maths 2019