Use Dani's method to work out 3 × 27

4 Use a written method to complete the multiplications.

a) 38 × 6 =

b) 71 × 3 =

c) 45 × 9 =

d) 52 × 5 =

e) 29 × 8 =

f) 17 × 4 =

5 Class 4 is selling tickets for a play.

Tickets cost £5 per person.

56 tickets have been sold so far.

How much money has Class 4 collected?

6 Rosie buys 8 bunches of flowers. Each bunch has 17 flowers.
How many flowers does she have altogether?

© White Rose Maths 2019