4 Work out the multiplications.

a) 52 × 34 = ☐

c) 46 × 64 = ☐

b) 22 × 56 = ☐

d) 47 × 63 = ☐

5 A machine prints 92 labels every minute.

How many labels will it print in three-quarters of an hour?

☐

6

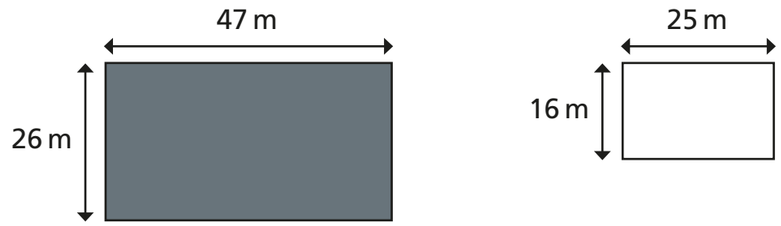

Here are two rectangles.

a)

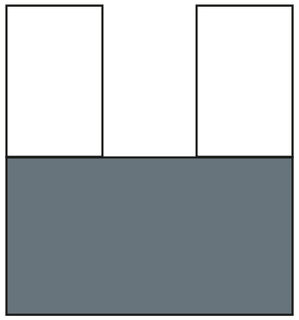

What is the area of this compound shape?

☐

b)

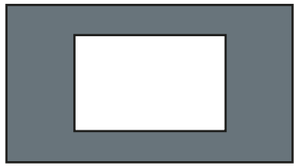

What is the area of the shaded part?

☐

Compare methods and answers with a partner.
What is the same and what is different?

© White Rose Maths 2019