What is a fraction?

1 What fraction of each shape is shaded?

a)

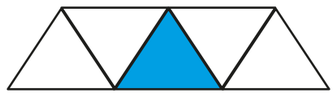

b)

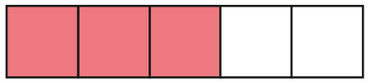

c)

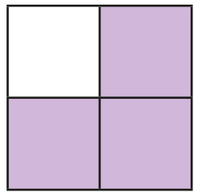

d)

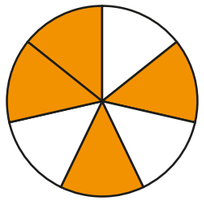

2 Shade each diagram to represent the fractions.

a)

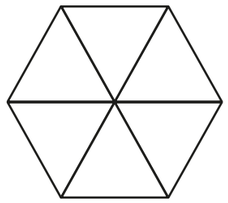

$\frac{1}{6}$

b)

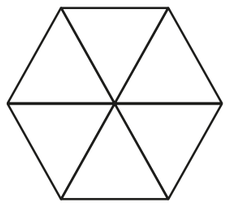

$\frac{5}{6}$

c)

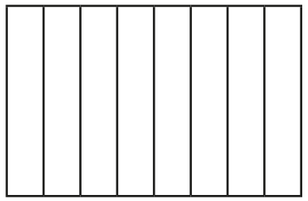

$\frac{5}{8}$

d)

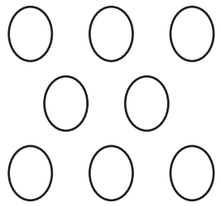

$\frac{5}{8}$

3 Circle the unit fractions.

$\frac{1}{3}$ $\frac{1}{5}$ $\frac{3}{5}$ $\frac{1}{8}$ $\frac{2}{3}$ $\frac{10}{11}$

How do you know which are unit fractions?

4 **a)** Tick the shapes with one third shaded.

A

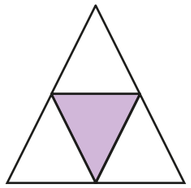

B

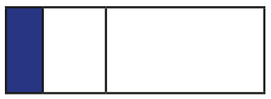

C

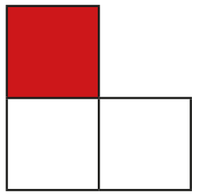

D

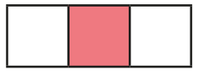

E

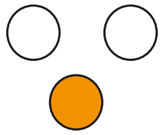

F

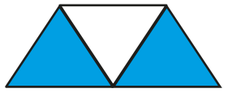

G

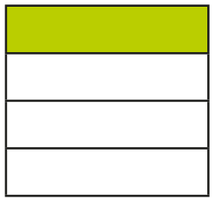

b) Complete the sentences to describe the shapes with one third shaded.

There are ☐ equal parts altogether.

☐ out of ☐ equal parts is shaded.

☐ of the shape is shaded.

© White Rose Maths 2019